Affiliation No : 330881

GD GOENKA PUBLIC SCHOOL

Under the Aegis of G D Goenka Group , New Delhi PURNEA

WINTER HOLIDAY ENGAGEMENT

2024-25

GRADE I

Affiliation No : 330881

GD GOENKA PUBLIC SCHOOL

Under the Aegis of G D Goenka Group , New Delhi PURNEA

HOLIDAY ENGAGEMENT

Dear Parents,

As we eagerly approach the winter vacation, we are delighted to unveil our holiday homework plan, crafted with the intention of fostering engagement and enhancing your child's capabilities in a meaningful way. We have meticulously designed assignments that not only stimulate creativity but also encourage critical thinking and the practical application of acquired skills.

This assignment serves as a platform to harness the creative energy of the children, and we enthusiastically invite you to actively participate in this enriching learning process alongside them.

Wishing you and your loved ones a joyous festive season filled with warmth, laughter, and the spirit of giving. May the upcoming New Year usher in prosperity and success for all!

Affiliation No : 330881

GD GOENKA PUBLIC SCHOOL

Under the Aegis of G D Goenka Group , New Delhi PURNEA

INSTRUCTIONS FOR THE STUDENTS

1. Homework should be completed as per the given instructions whether in a notebook or an A4 sheet chart paper.

2. It should be labelled properly indicating the name, class, section and subject clearly.

3. Homework will be assessed based on neat handwriting, presentation, creativity, content and timely submission of the work.

4. While we emphasize the importance of the holiday homework, we also want to stress on the significance of spending quality time with family during this festive season. Encourage your child to relish these moments, embrace the joy of the festivals, and create lasting memories with loved ones.

Wishing you a Merry Christmas and a Happy New Year once again. May the holiday season bring happiness and prosperity to your home!

WINTER HOLIDAY ENGAGEMENT
2024-2025
Grade- I

English

Fill in the feminine gender of these words. Choose from the words in the box.

sister	lioness	aunt	woman	queen
daughter	lady	princess	Mrs.	mother
mama	granddaughter	duck	she	hen
witch	madam	cow	waitress	peahen

Masculine	Feminine	Masculine	Feminine
brother		lion	
father		man	
king		uncle	
prince		son	
Mr.		gentleman	
papa		drake	
peacock		waiter	
grandson		rooster	
bull		he	
sir		wizard	

2. LITERATURE -

Ch-6 The Cap seller and the Monkeys- Write the correct flow of the story -Exercise-C pg-24 in your English notebook.

3. CREATIVE WRITING -

Write five sentences on 'How you spent your winter vacation ' or on ' Christmas Day' in your English notebook.

4. READING -

Read the story The cap seller and the Monkeys ch-6 and underline the describing words in the textbook.

5. HANDWRITING -

Write the story The cap seller and the monkeys Chapter 6 in your handwriting notebook in good handwriting.

6. PROJECT -

In A4 Sheet Paste your photo and write 7-8 words that describe you. And decorate the page as you like.

MATHEMATICS

Write the answer of the following questions.

1. Which object is longer: your pencil or your eraser?

Ans-

2. What unit do we use to measure the length of a table: centimeters or meters?

Ans-

3. Which is heavier: a book or a water bottle?

Ans-

4. If you have a feather and a stone, which one is lighter?

Ans-

5. What tool do we use to measure the weight of fruits: grams or kilograms?

Ans

WORD PROBLEM

6. Riya has ₹5, and her mother gives her ₹5 more. How much money does Riya have now?

Ans-

7. Chocolate costs ₹8. If you have ₹10, how much money will you get back?

Ans-

8. You have 2 coins of ₹2. How much money do you have?

Ans-

9. A pencil costs ₹4, and an eraser costs ₹6. How much do both items cost together?

Ans-

10. Rohan has ₹10, and Meera has ₹5. Who has more money?

Ans

EVS

Mode of Transport

Mode of Transport is a term used to define the ways of transportation

- Air Transport
- Land Transport
- Water Transport

Read the vehicles name and write down in the correct box.

Rocket | Bus | Ship | Train | Helicopter

Boat | Truck | Car | Aeroplane | Yatch

Air Transport	Land Transport	Water Transport
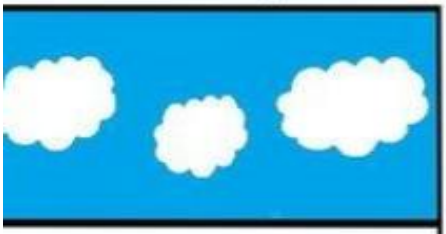	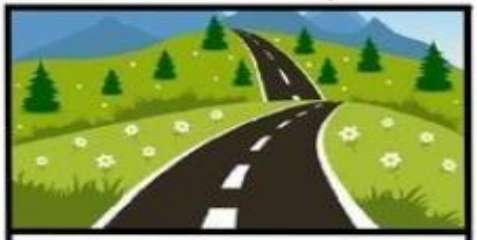	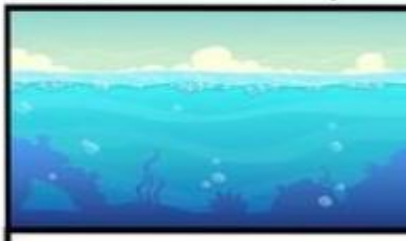

Safe or Unsafe

Identify whether the activities given below are 'safe' or 'unsafe'. Put a tick mark in the correct box.

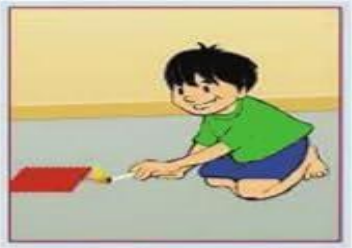

Safe ☐ Unsafe ☐

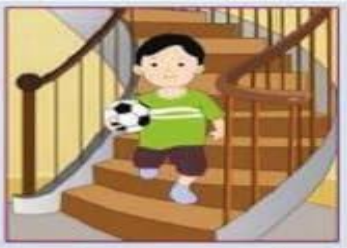

Safe ☐ Unsafe ☐

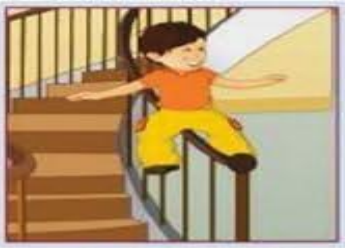

Safe ☐ Unsafe ☐

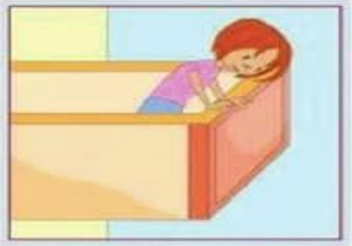

Safe ☐ Unsafe ☐

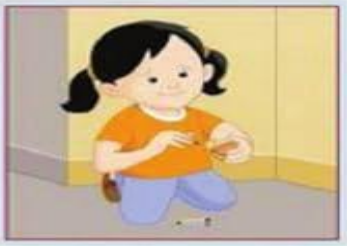

Safe ☐ Unsafe ☐

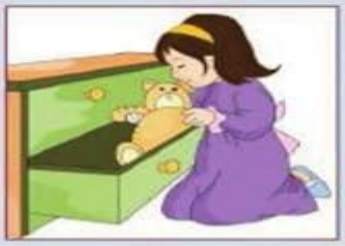

Safe ☐ Unsafe ☐

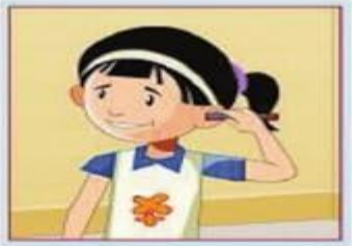

Safe ☐ Unsafe ☐

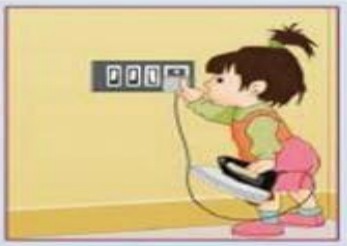

Safe ☐ Unsafe ☐

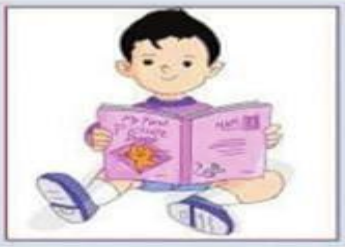

Safe ☐ Unsafe ☐

PROJECT WORK-

1. Make any four different farm or pet animals with clay.
2. IN A4 SHEET DRAW OR PASTE TWO PICTURE EACH OF LAND, AIR AND WATER TRANSPORT.

Recognize and identify the names and properties of common 2D shapes.

Square	Circle	Rectangle	Triangle

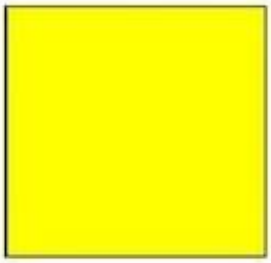

This 2D shape is a _____.

It has _____ corners.

It has _____ sides.

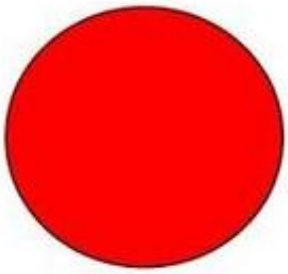

This 2D shape is a _____.

It has _____ corners.

It has _____ sides.

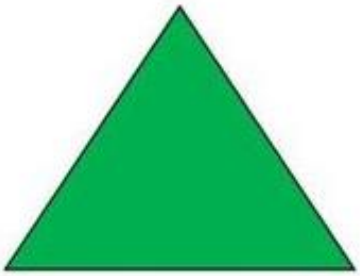

This 2D shape is a _____.

It has _____ corners.

It has _____ sides.

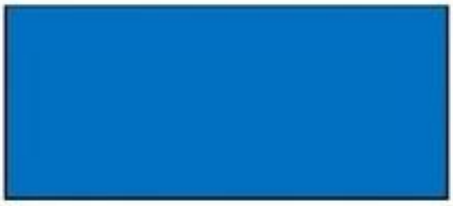

This 2D shape is a _____.

It has _____ corners.

It has _____ sides.

CLASSIFYING ANIMALS

Drag and drop the animals in their appropriate habitat!

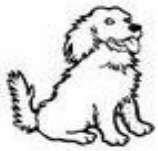

DOG

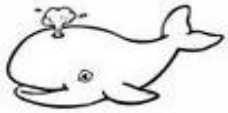

WHALE

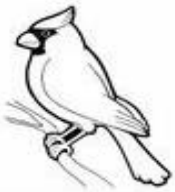

BIRD

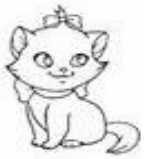

CAT

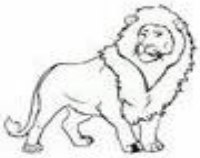

LION

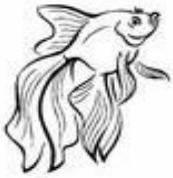

FISH

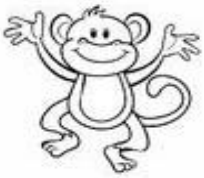

MONKEY

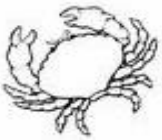

CRAB

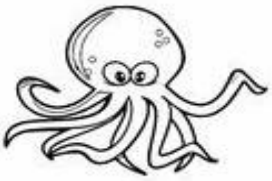

OCTOPUS

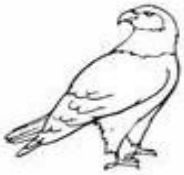

EAGLE

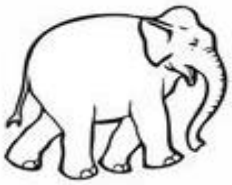

ELEPHANT

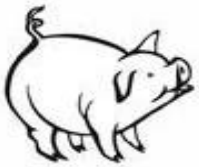

PIG

LAND	WATER	TREE

Hindi

चित्र देखकर खाली जगह को भरें।

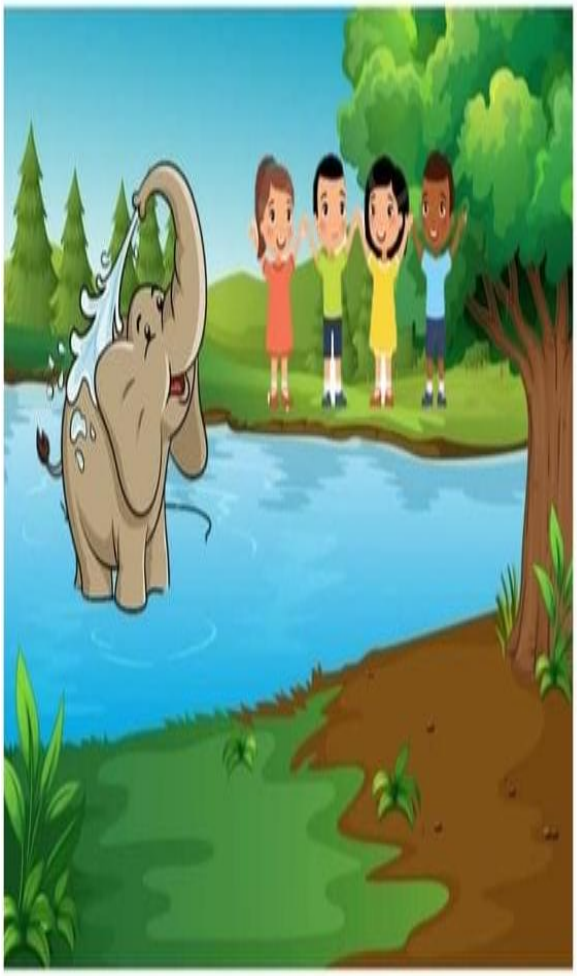

चित्र मे एक तालाब है।

1. एक ____ तालाब मे नहा रहा है।
2. वह अपनी ____ से पानी फेंक रहा है।
3. ____ हाथी को देख रहे है।
4. वे हाथी को देखकर ____ हो रहे है।

उल्टे अर्थ वाले शब्द:-

संकेत:- नीचे, बैठी, धीरे, सत्य _____

क) घोड़ा तेज दौड़ता है और हाथी _____

ख) चिड़िया पेड़ के ऊपर बैठी है और मुर्गी _____

ग) माँ _____ बैठी है और बच्चा खड़ा।

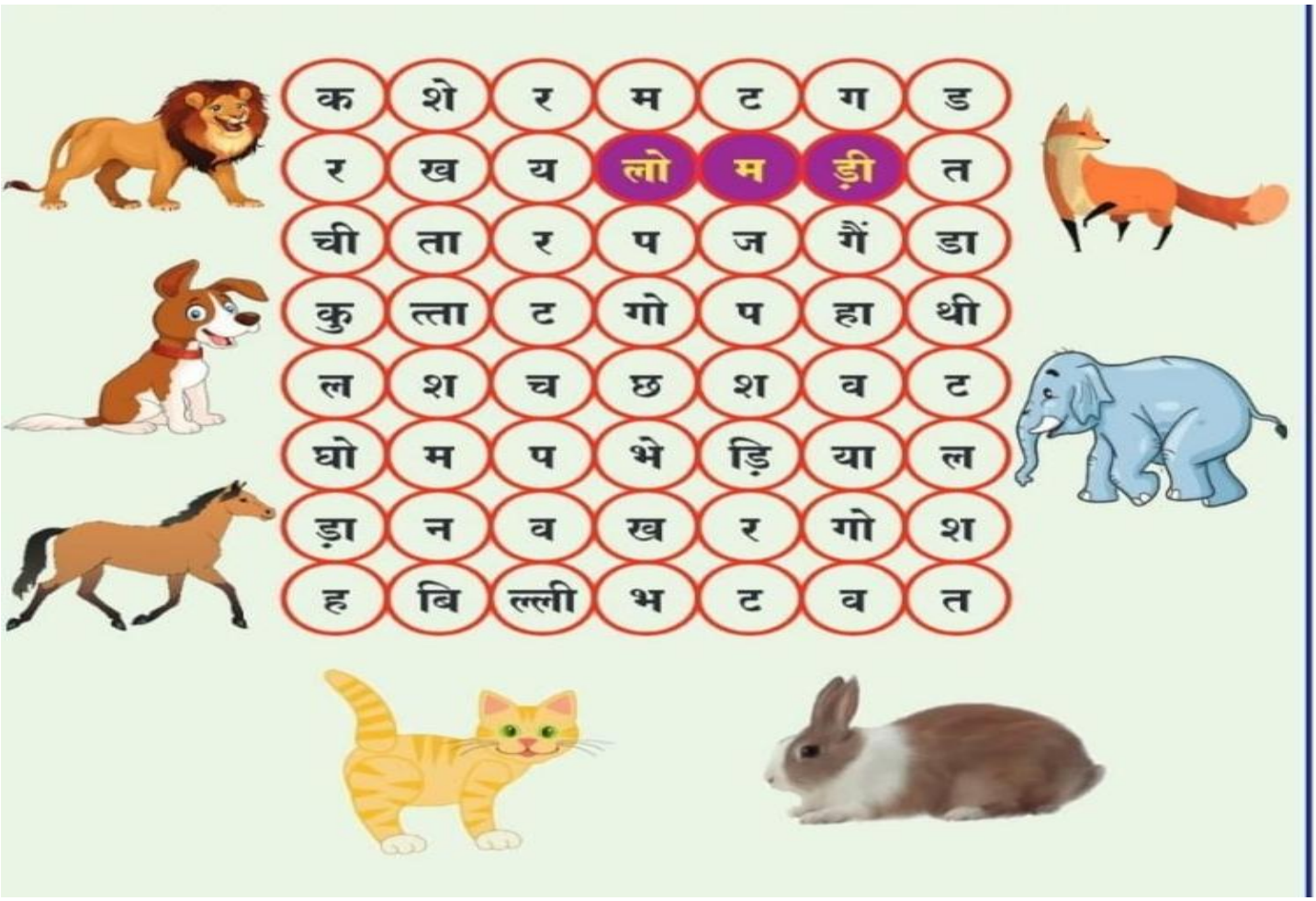

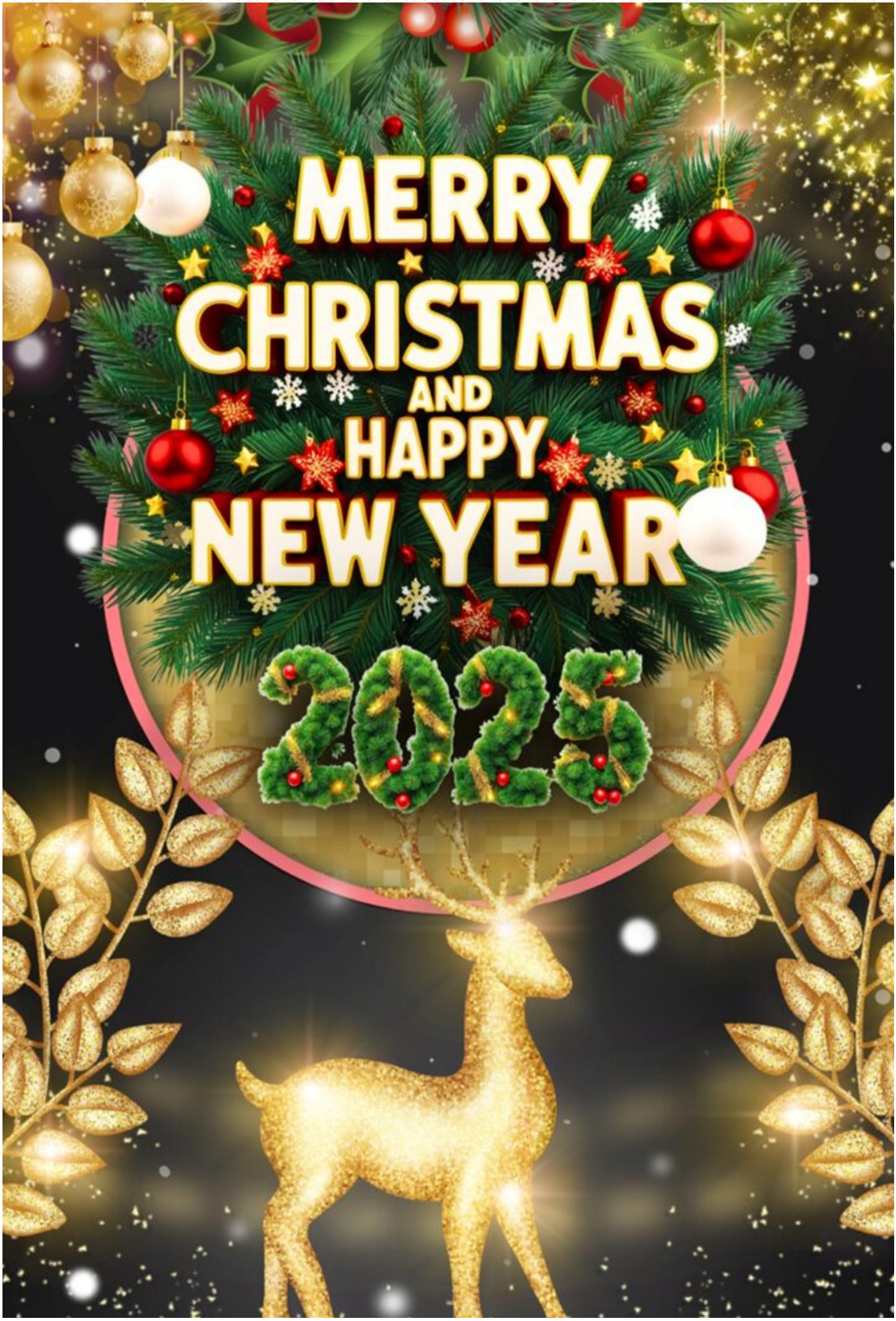

वर्ग पहेली में से जानवरों के नाम छाँटकर लिखिए।

MERRY
CHRISTMAS
AND
HAPPY
NEW YEAR
2025